Interpreting Bar Graphs Practice

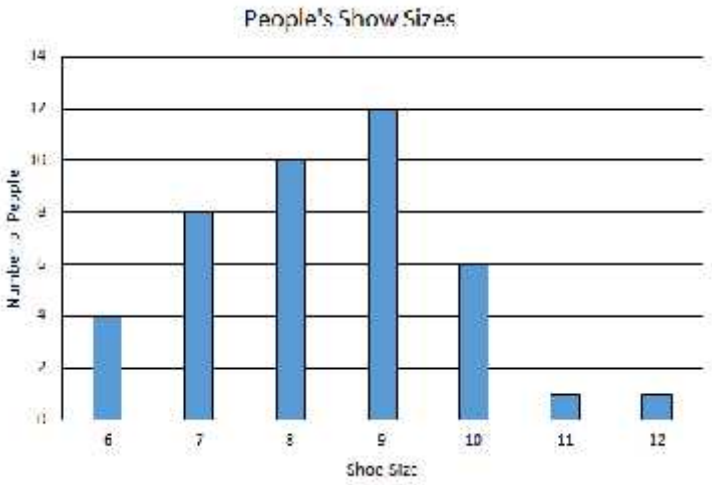

1. What shoe size has the most number of people?

2. Which shoe size has the least number of people?

3. How many people participated in this survey according to the chart?

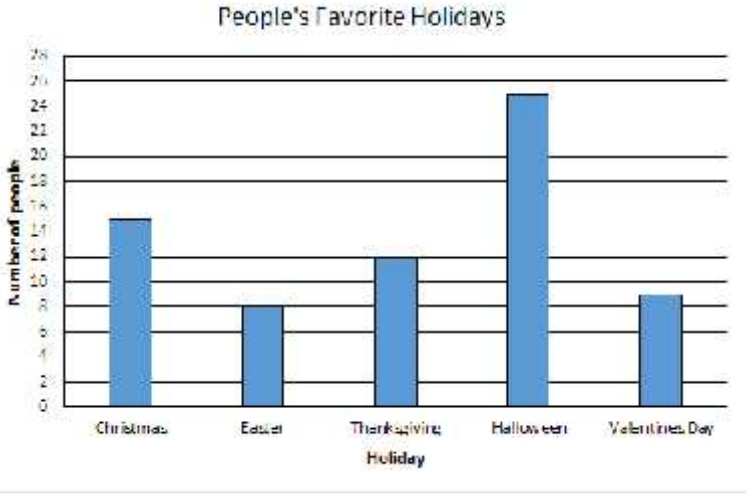

1. According to the chart, what is the most popular holiday?

2. How many people were involved in this survey?

Interpreting Bar Graphs Practice

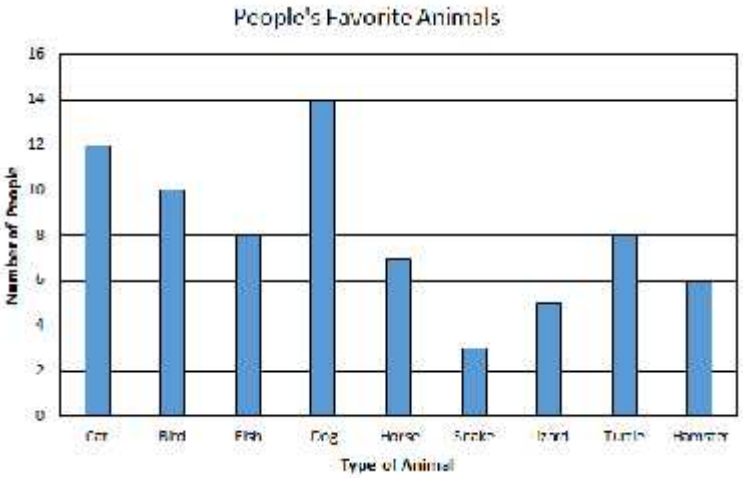

1. What is the total number of people who voted in this study?

2. Which two animals have the same number of likes?

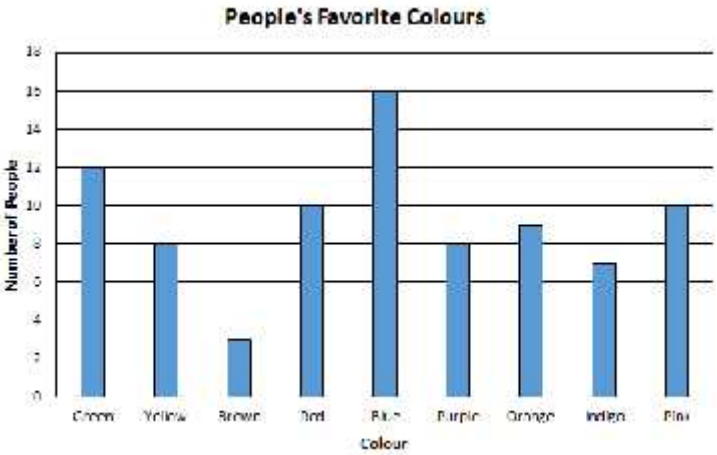

1. How many people participated in this survey?

2. Which two colours received the same number of votes?

3. What is the vote range in this data set?